13 PUZZEL

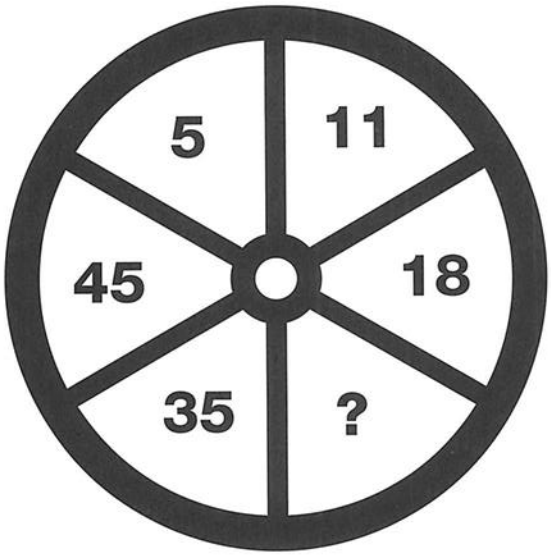

Welk getal ontbreekt in deze cirkel?

14 PUZZEL

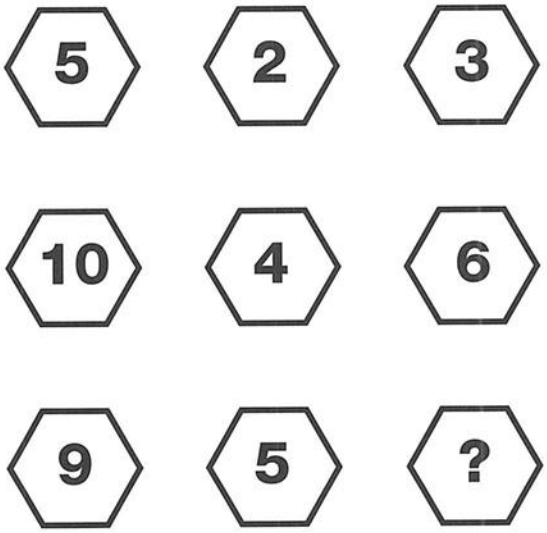

Welk cijfer maakt deze reeks compleet?

15 PUZZEL

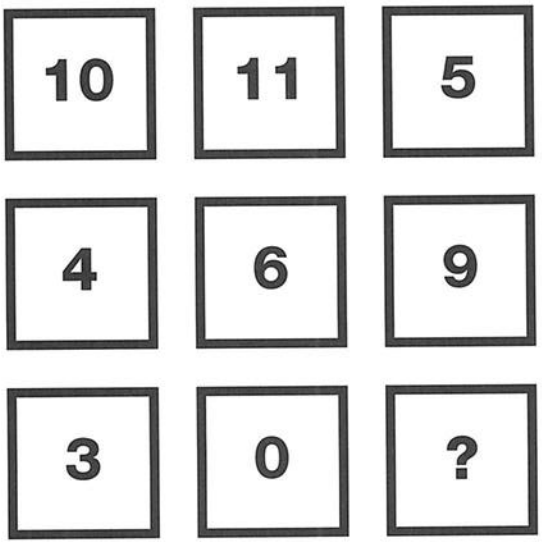

Welk cijfer moet op de plaats van het vraagteken komen?

16 PUZZEL

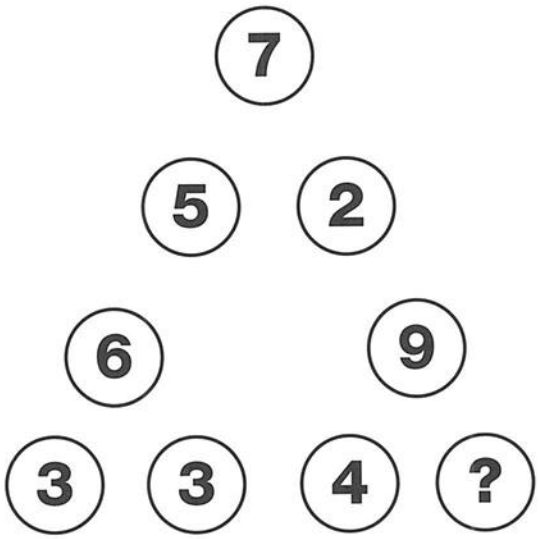

Welk cijfer moet in deze driehoek op de plaats van het vraagteken komen?

NIVEAU 3

17 PUZZEL

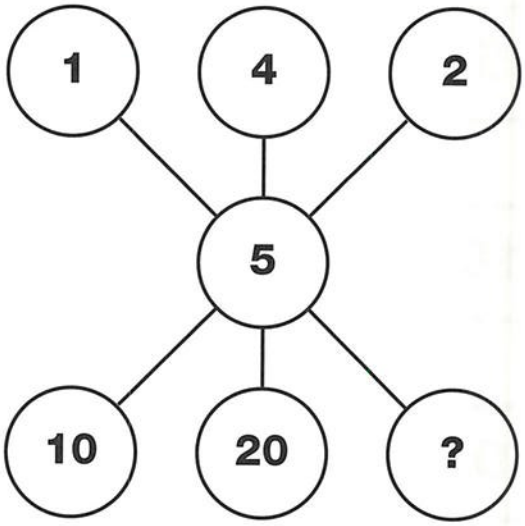

Welk cijfer ontbreekt?

18 PUZZEL

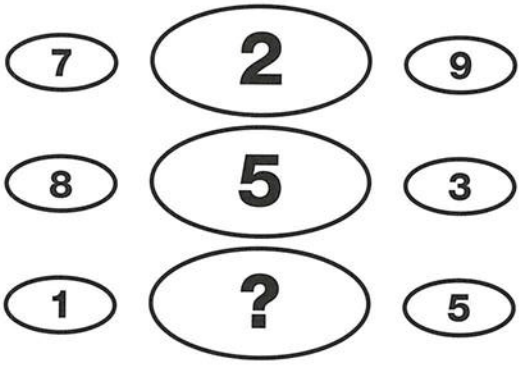

Wat moet er logischerwijs op de plaats van het vraagteken komen?

19 PUZZEL

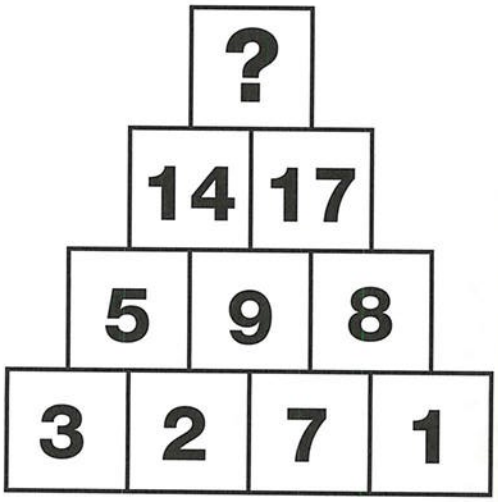

Welk getal vormt de top van de piramide?

20 PUZZEL

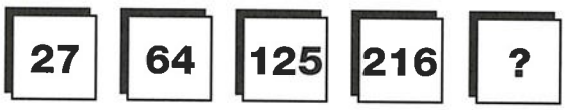

Welk getal maakt de reeks compleet?

21 PUZZEL

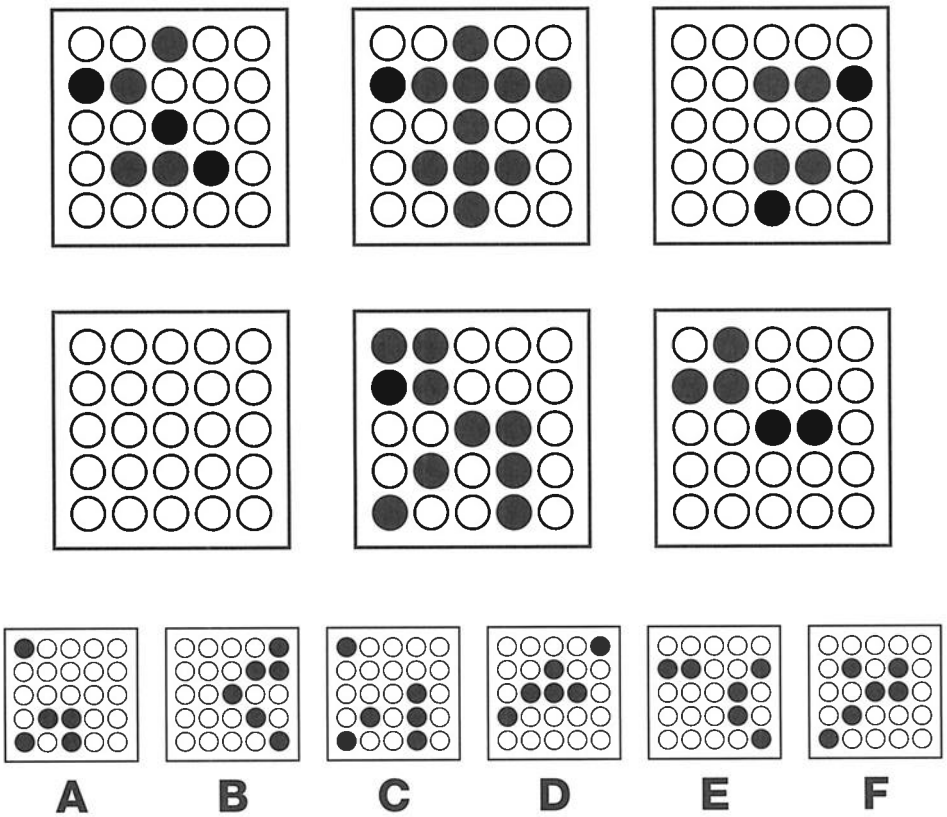

Welk van de patronen A–F moet op de lege plaats komen?

22 PUZZEL

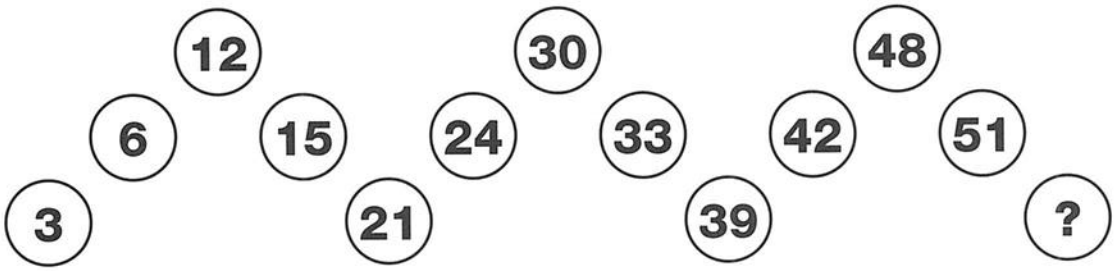

Wat moet er logischerwijs op de plaats van het vraagteken komen?

23 PUZZEL

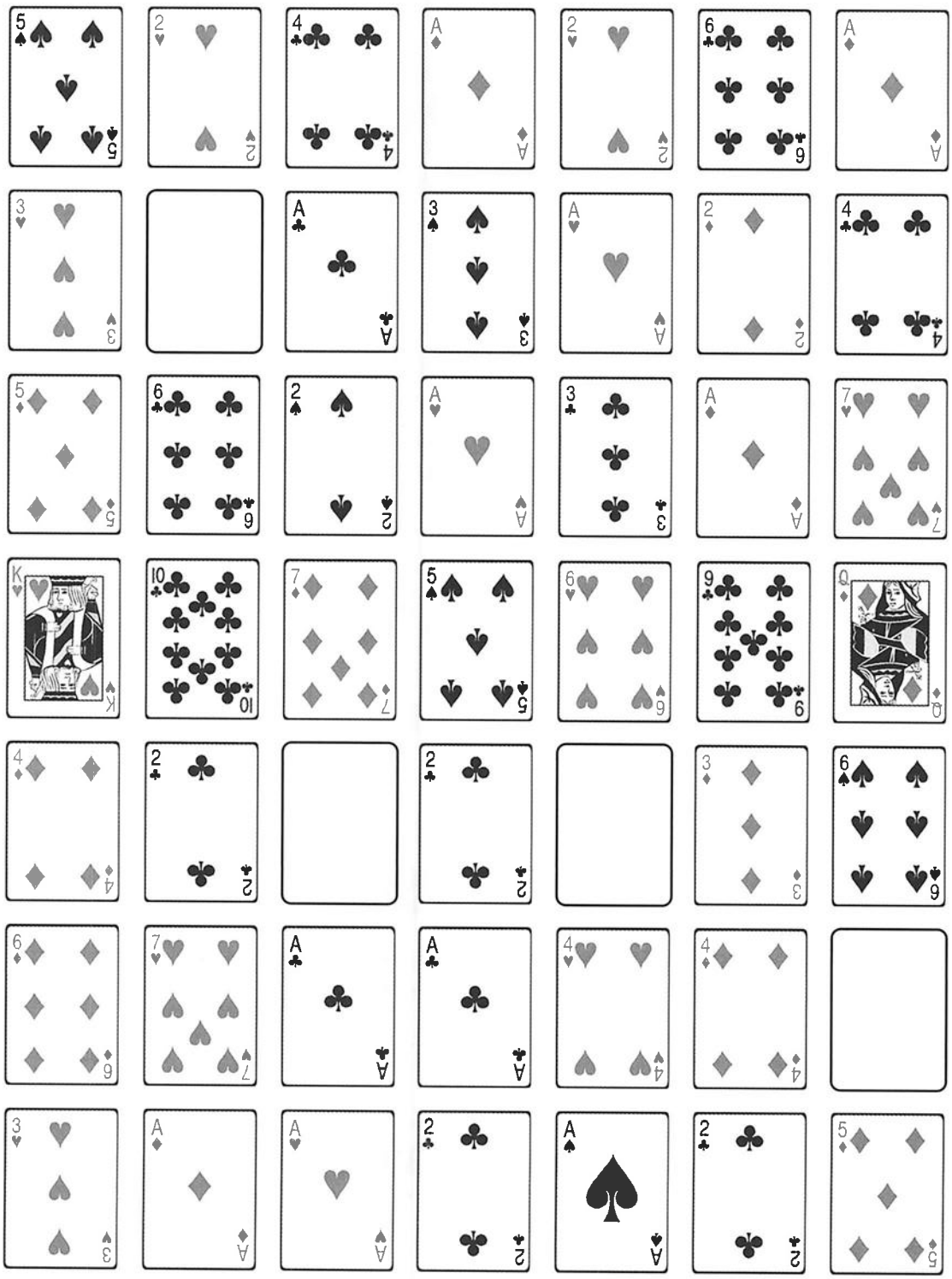

Welke speelkaarten moeten op de lege plaatsen komen?

24 PUZZEL

Welk getal ontbreekt?

3	5	7	11	?

25 PUZZEL

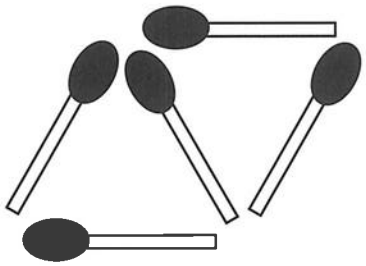

Deze vijf lucifers vormen twee gelijkzijdige driehoeken. Kunt u door het toevoegen van een lucifer en het verplaatsen van twee andere acht gelijkzijdige driehoeken maken?

26 PUZZEL

Welke letters horen niet in de ovalen (een per ovaal)?

1

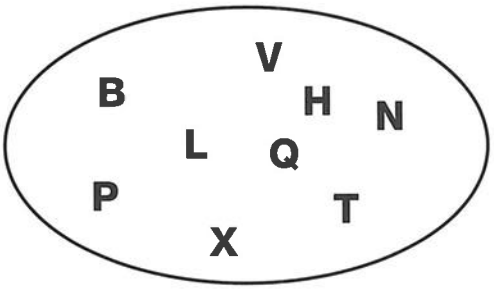

2

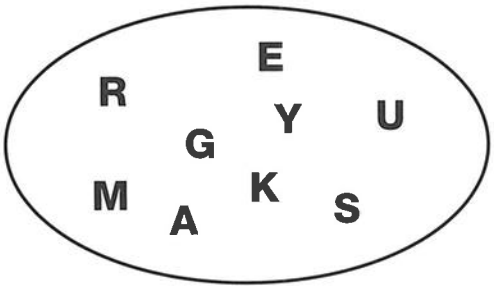

27 PUZZEL

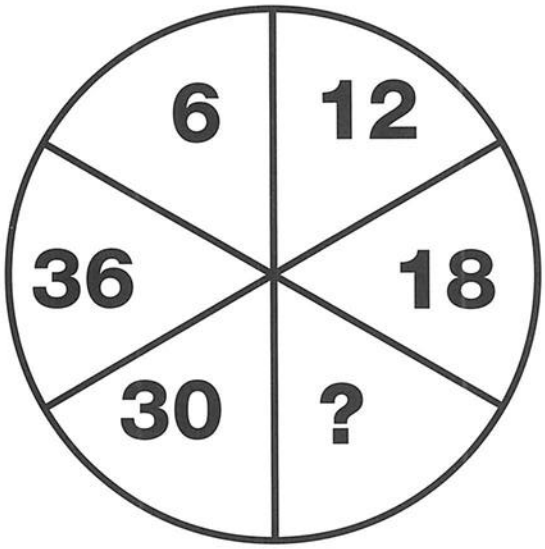

Welk getal moet op de plaats van het vraagteken komen?

NIVEAU 3

1 PUZZEL

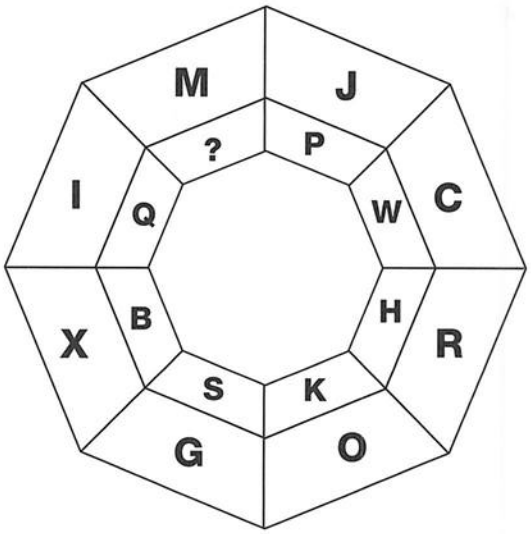

Welke letter maakt de puzzel compleet?

2 PUZZEL

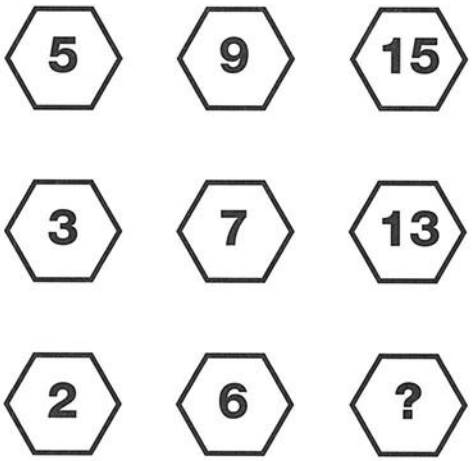

Welk getal ontbreekt?

3 PUZZEL

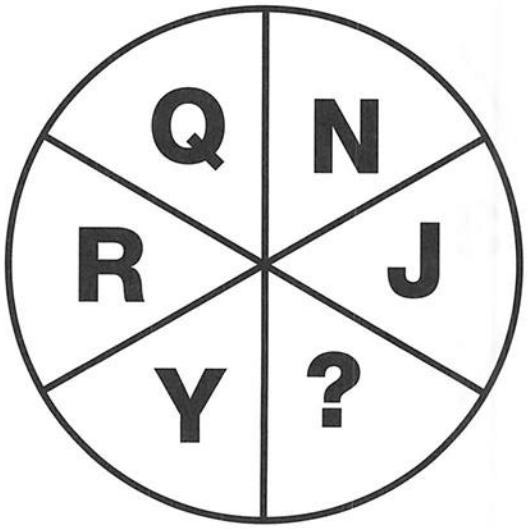

Welke letter moet op de plaats van het vraagteken komen?

4 PUZZEL

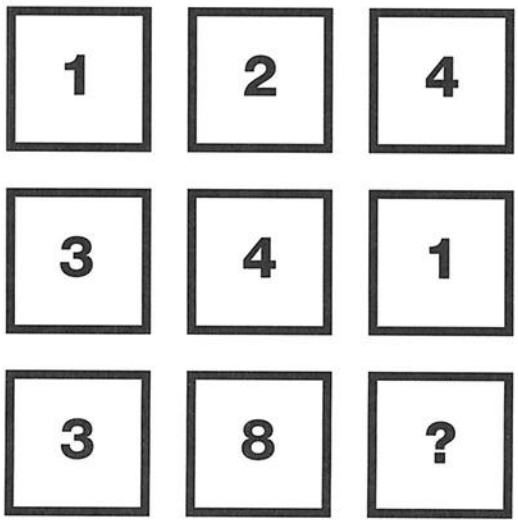

Wat moet er logischerwijs op de plaats van het vraagteken komen?

5 PUZZEL

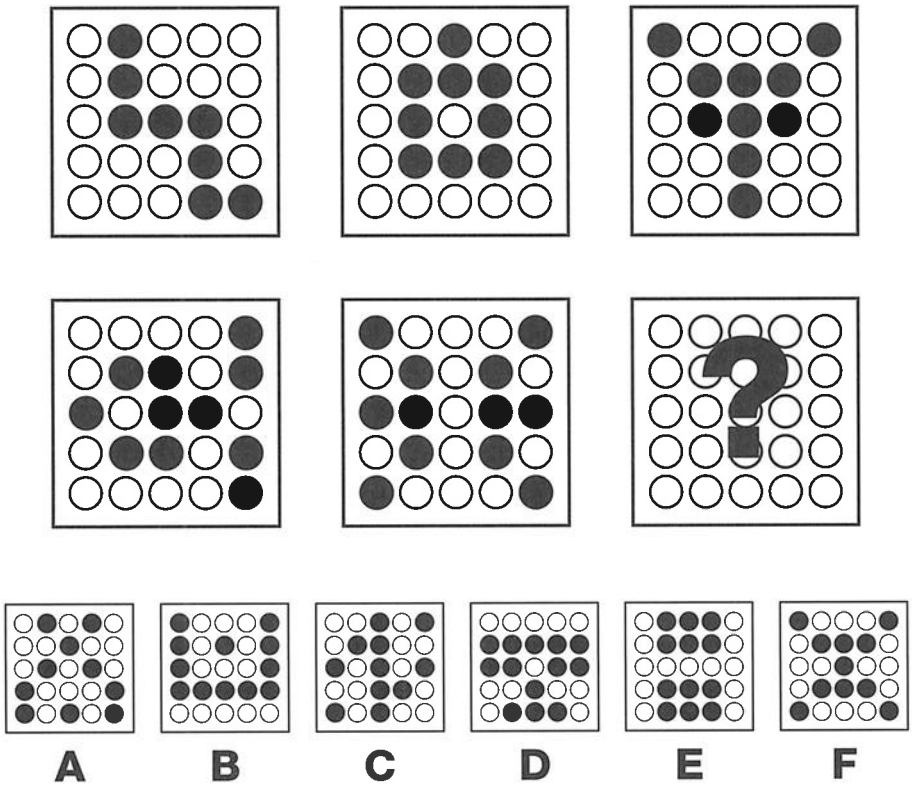

Welk van de patronen A–F moet op de plaats van het vraagteken komen?

6 PUZZEL

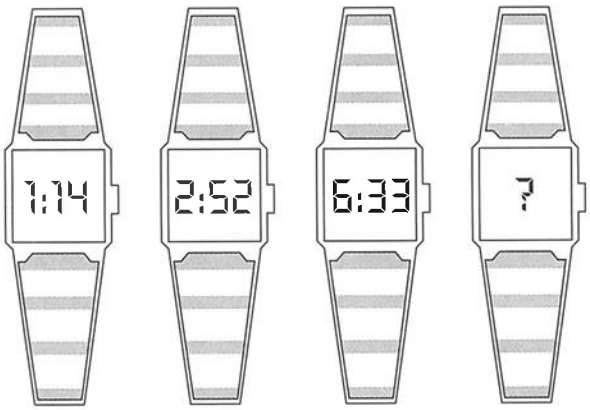

Welke tijd moet op het laatste horloge verschijnen?

7 PUZZEL

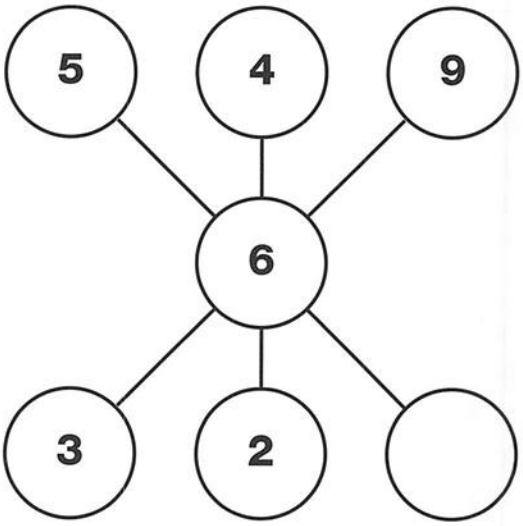

Welk cijfer hoort in de lege cirkel?

8 PUZZEL

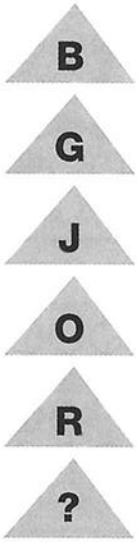

Welke letter ontbreekt?

9 PUZZEL

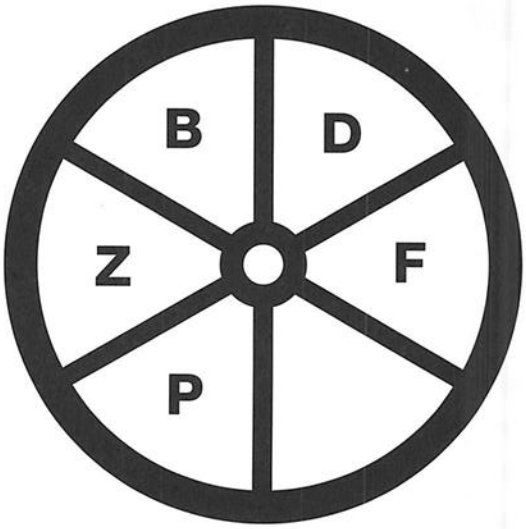

Welke letter ontbreekt
in het lege segment?

10 PUZZEL

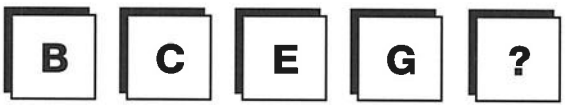

Welke letter maakt de reeks compleet?

11 PUZZEL

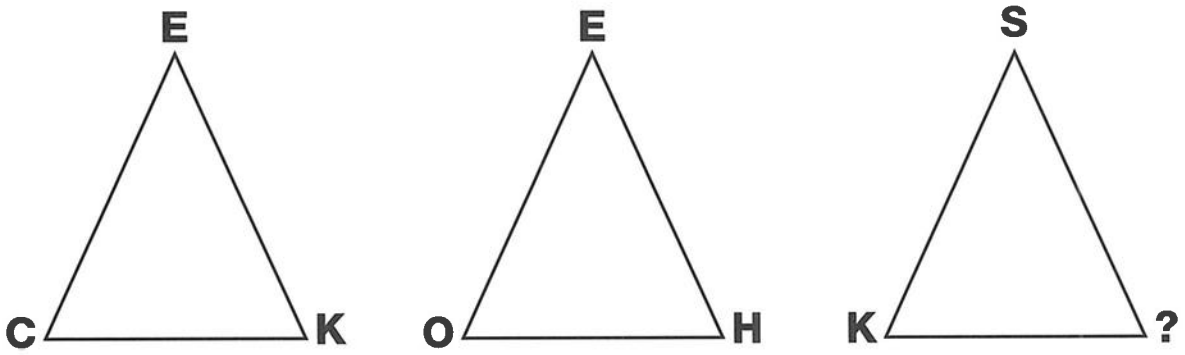

Wat moet er logischerwijs op de plaats van het vraagteken komen?

12 PUZZEL

Welke drie cijfers ontbreken in dit patroon?

1	6	2	0	2	4	2	8
2	0	2	?	3	0	3	5
2	4	3	0	3	6	4	2
2	8	3	5	4	?	4	9
3	2	4	0	4	8	5	6
3	6	4	5	5	4	6	?

13 PUZZEL

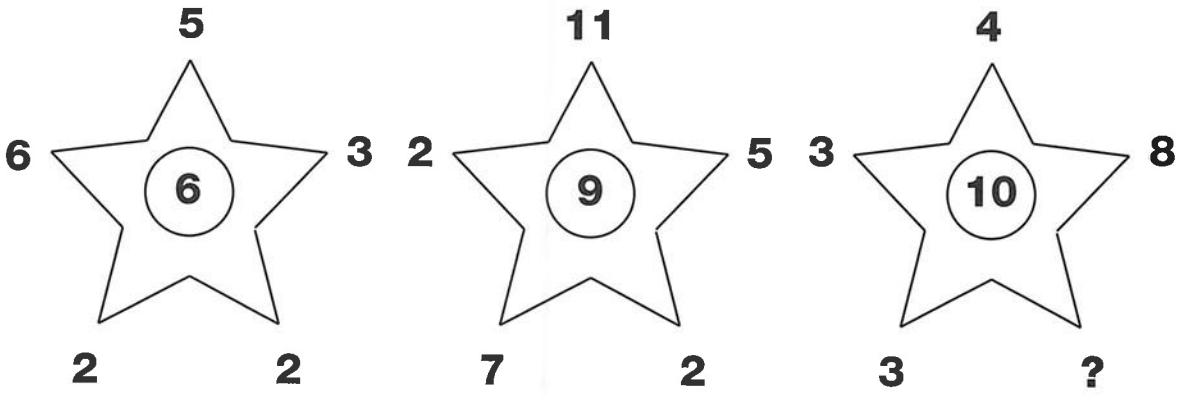

Welk getal ontbreekt?

14 PUZZEL

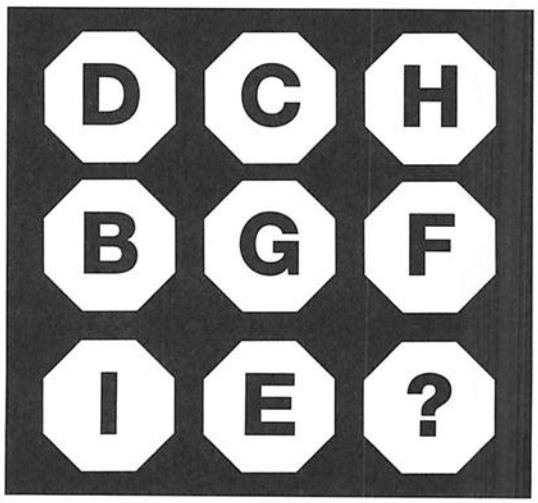

Welke letter ontbreekt?

15 PUZZEL

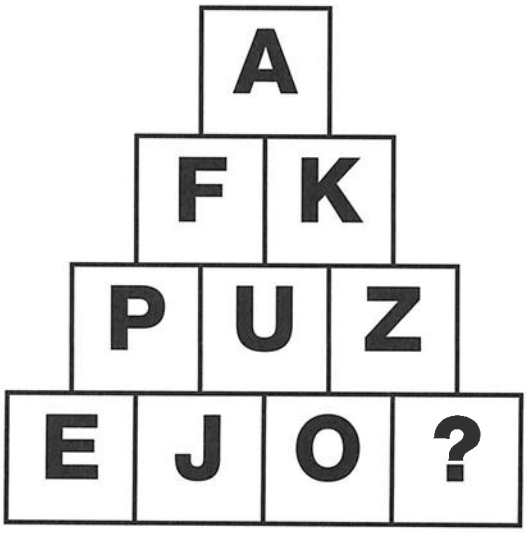

Wat moet er logischerwijs op de plaats van het vraagteken komen?

16 PUZZEL

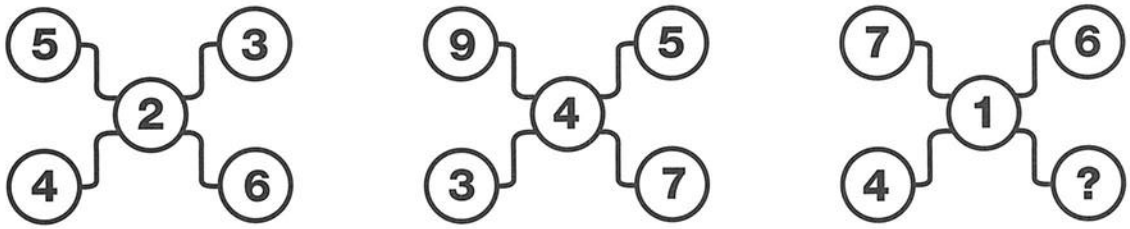

Welk cijfer ontbreekt in de laatste figuur?

17 PUZZEL

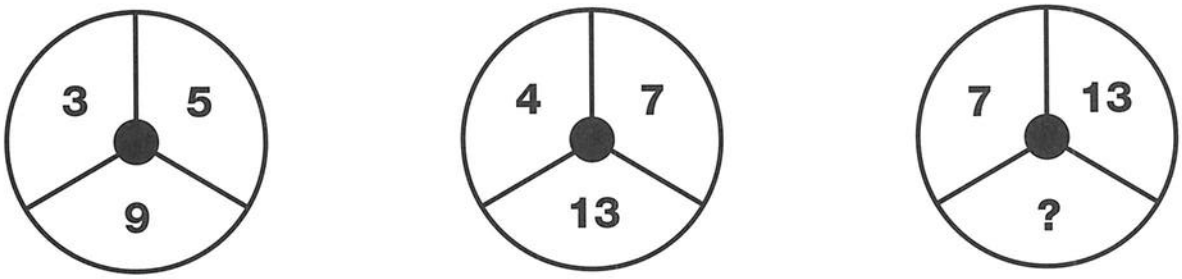

Welk getal ontbreekt?

18 PUZZEL

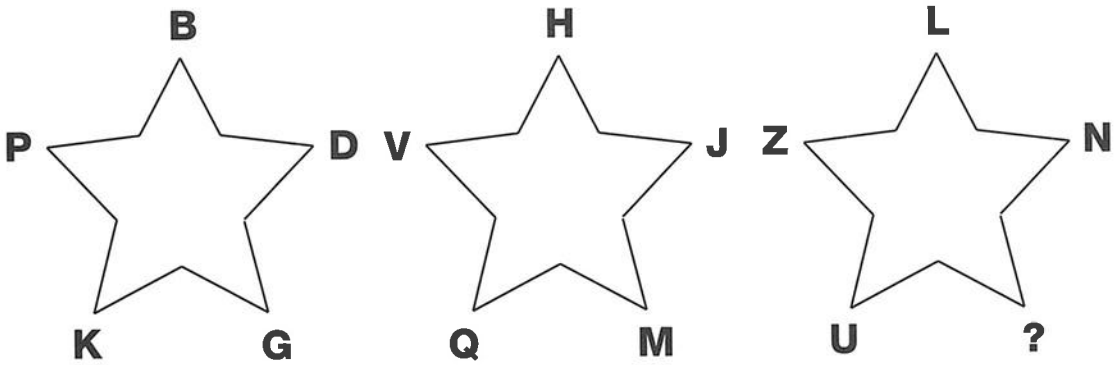

Welke letter maakt de puzzel compleet?

19 PUZZEL

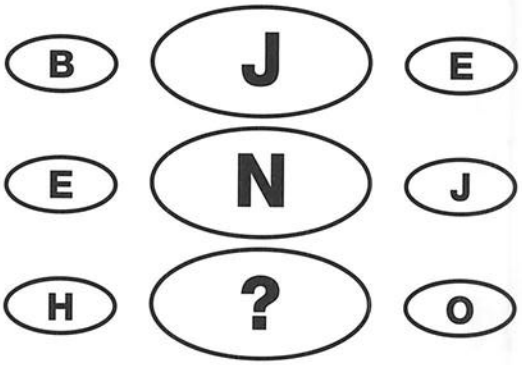

Welk getal maakt de reeks compleet?

20 PUZZEL

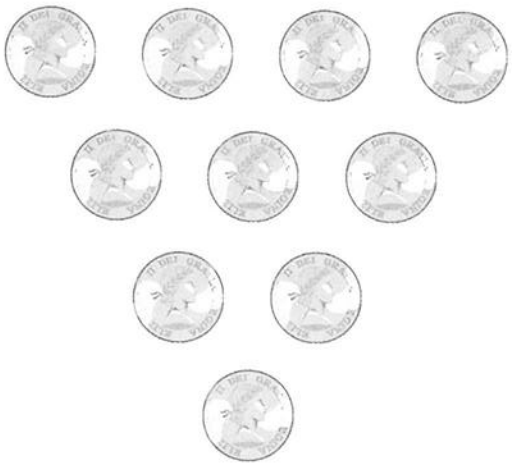

Kunt u door slechts drie munten te verplaatsen de driehoek met de punt naar boven laten wijzen?

21 PUZZEL

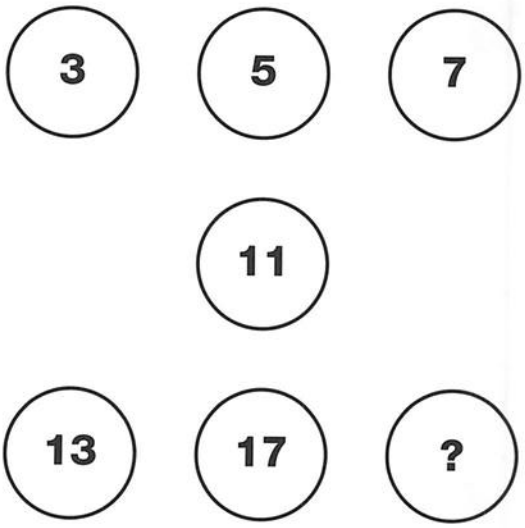

Welk getal ontbreekt?

22 PUZZEL

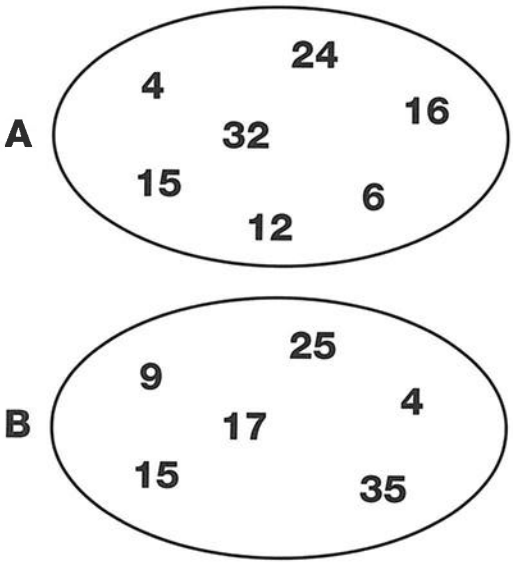

Welk getal hoort niet in ovaal A en welk niet in ovaal B?

23 PUZZEL

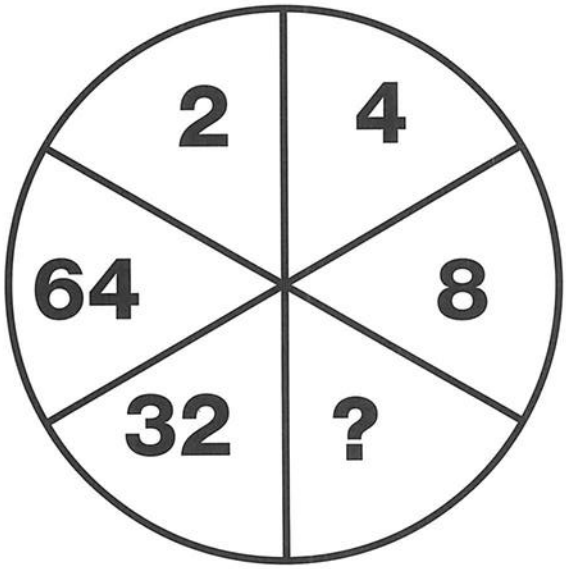

Welk getal ontbreekt?

24 PUZZEL

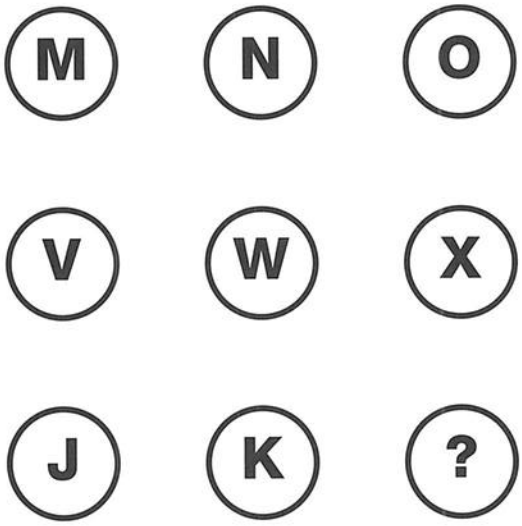

Welke letter maakt de puzzel compleet?

25 PUZZEL

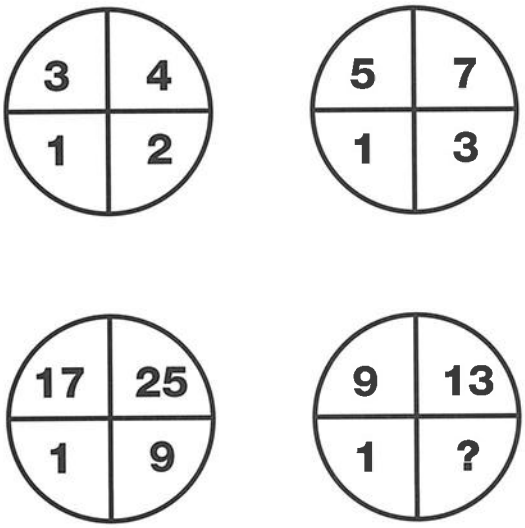

Wat moet er logischerwijs op de plaats van het vraagteken komen?

26 PUZZEL

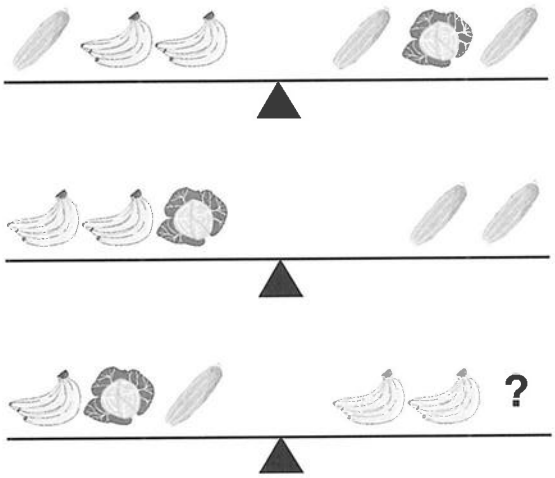

Wat moet op de onderste weegschaal worden gelegd om het evenwicht te herstellen?

NIVEAU 4

27 PUZZEL

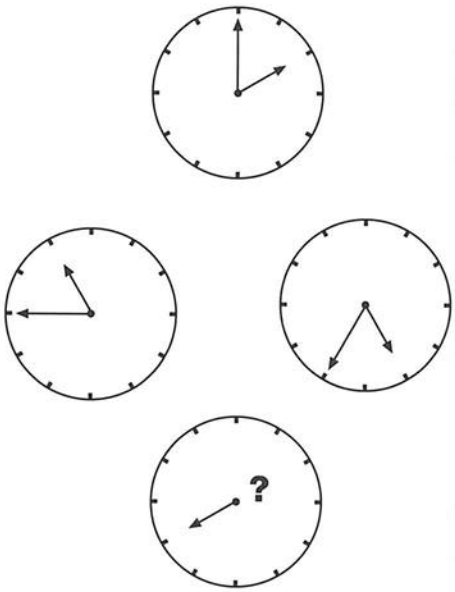

Waarheen wijst de ontbrekende wijzer?

28 PUZZEL

Welke letter ontbreekt?

G	E	H	M
D	L	K	P
Q	I	F	?
28	26	25	30

29 PUZZEL

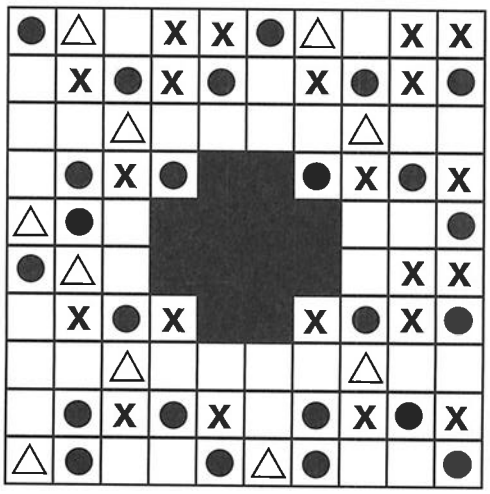

Welk puzzelstuk hoort op de plaats van het zwarte kruis?

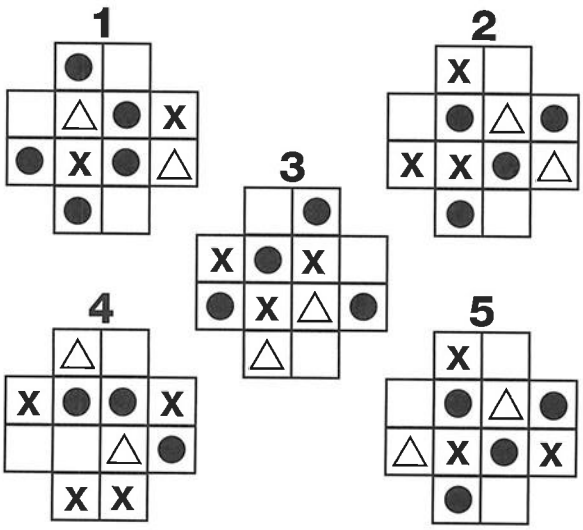

1 PUZZEL

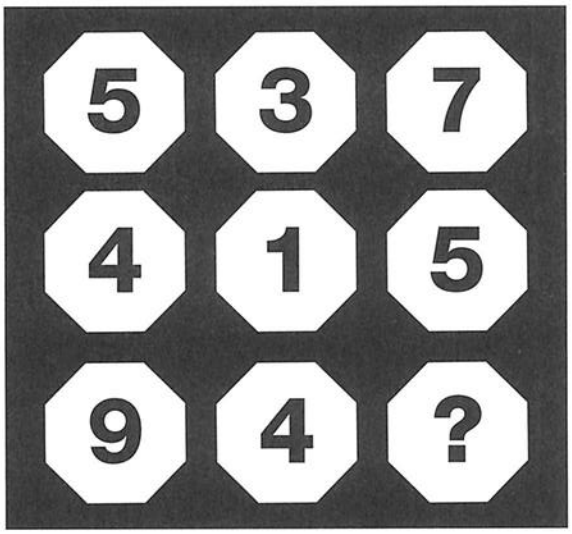

Welk getal ontbreekt?

2 PUZZEL

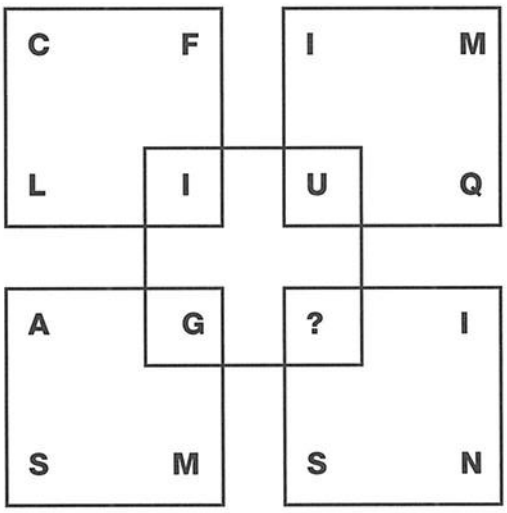

Welke letter moet op de plaats van het vraagteken komen?

3 PUZZEL

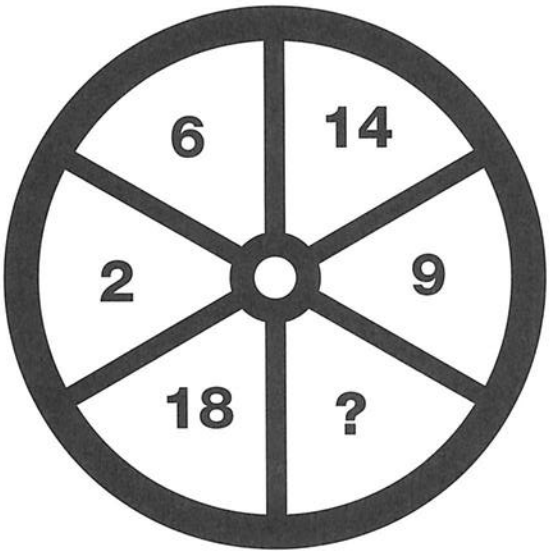

Wat moet er logischerwijs op de plaats van het vraagteken komen?

4 PUZZEL

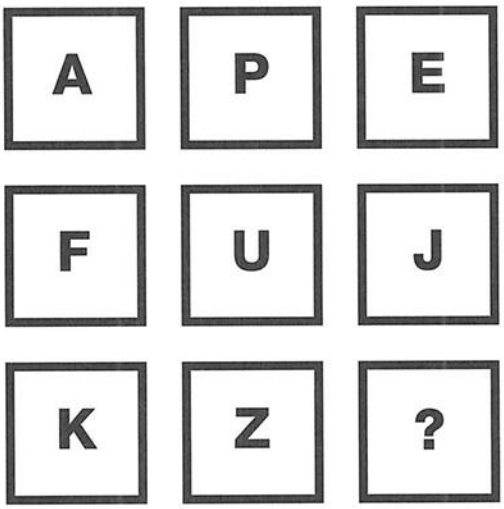

Welke letter maakt de puzzel compleet?

5 PUZZEL

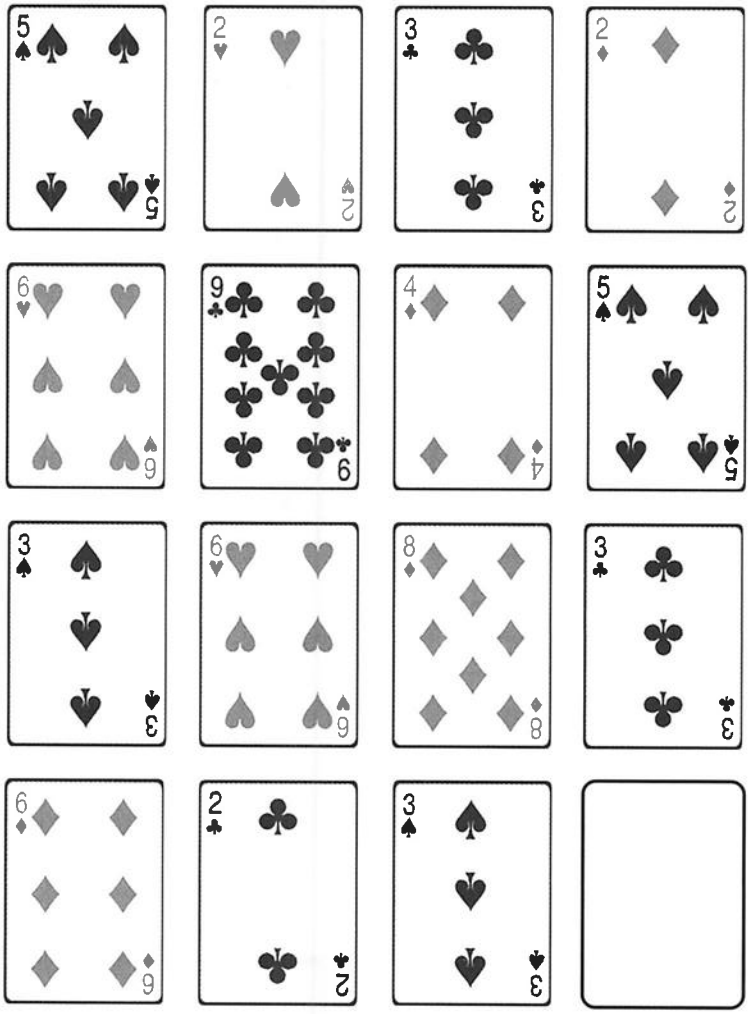

Welke kaart ontbreekt op de lege plaats?

6 PUZZEL

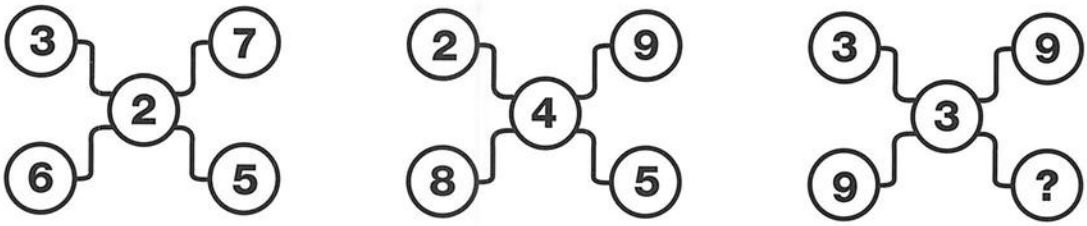

Welk cijfer moet logischerwijs op de plaats van het vraagteken in de laatste figuur komen?

7 PUZZEL

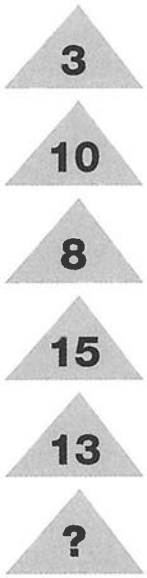

Welk getal ontbreekt?

8 PUZZEL

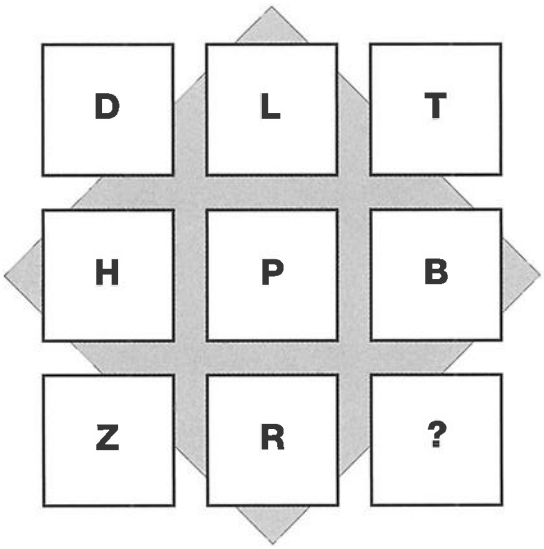

Welke letter maakt de puzzel compleet?

9 PUZZEL

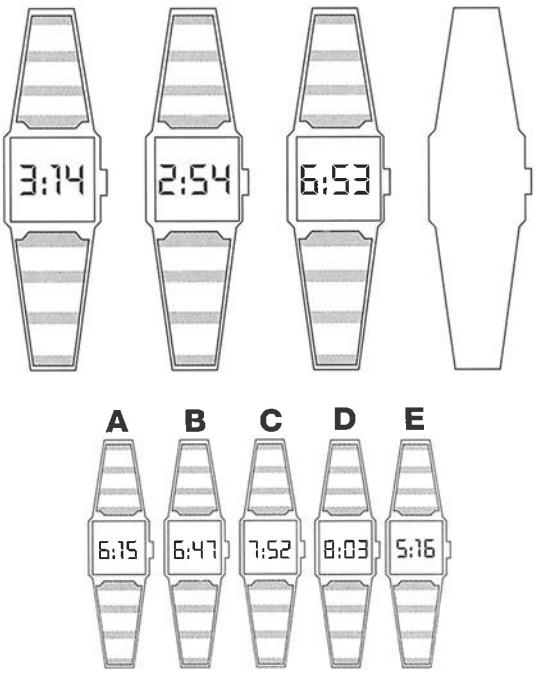

Welk van de horloges A–E moet op de lege plaats komen?

10 PUZZEL

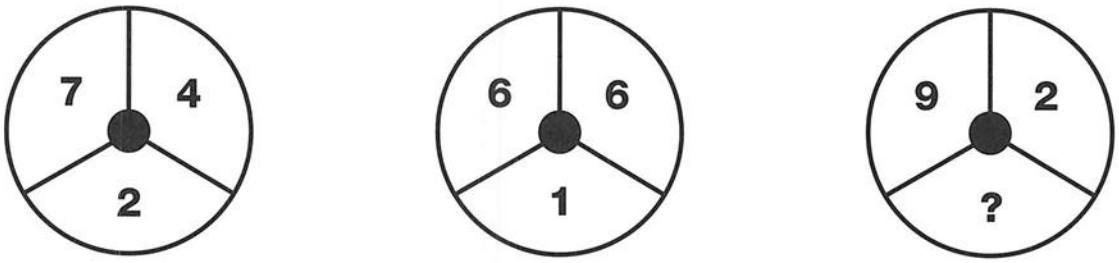

Welk cijfer ontbreekt?

11 PUZZEL

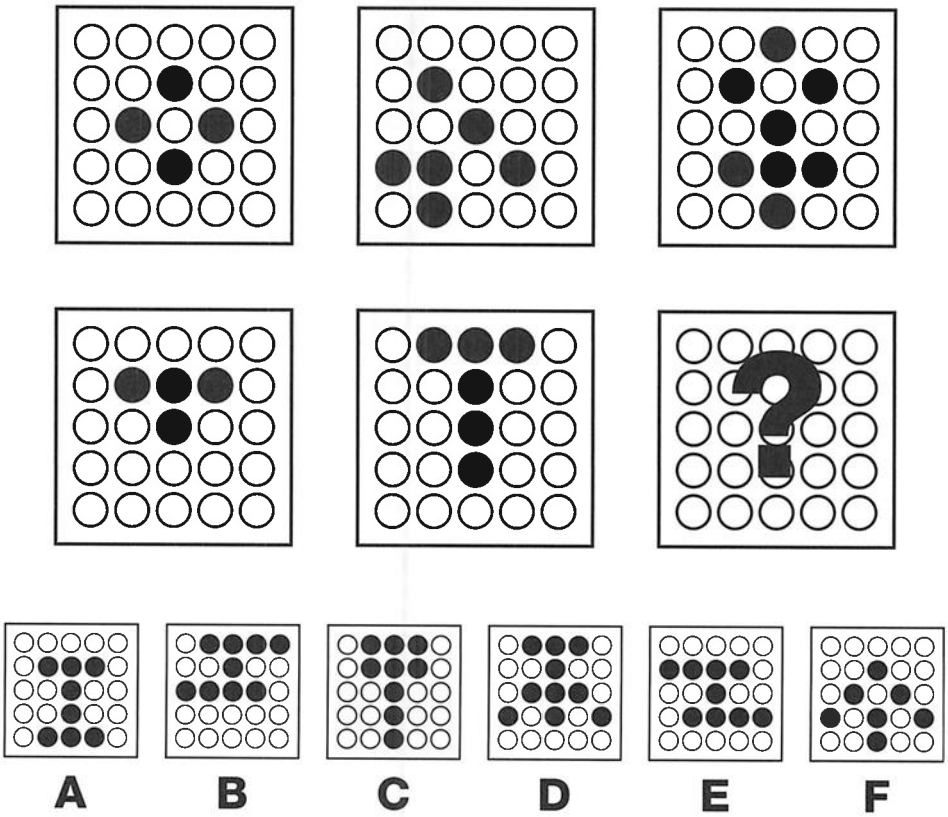

Welk van de patronen A–F moet op de plaats van het vraagteken komen?

12 PUZZEL

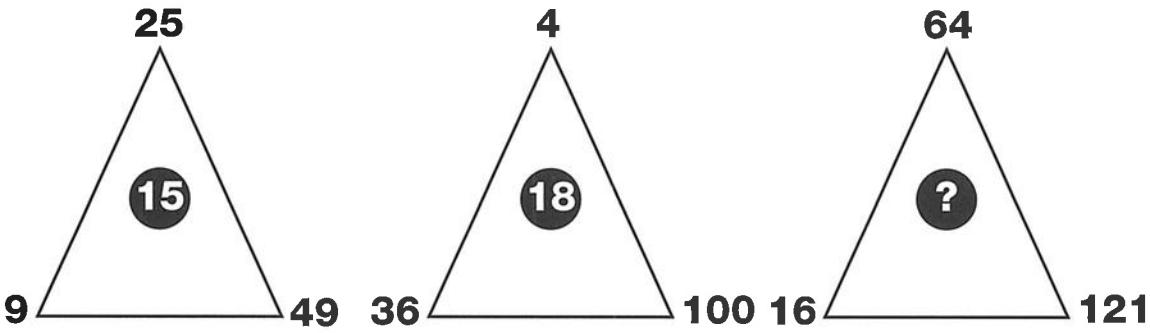

Welk getal ontbreekt?

13 PUZZEL

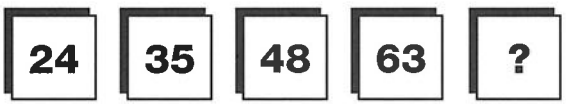

Wat moet er logischerwijs op de plaats van het vraagteken komen?

14 PUZZEL

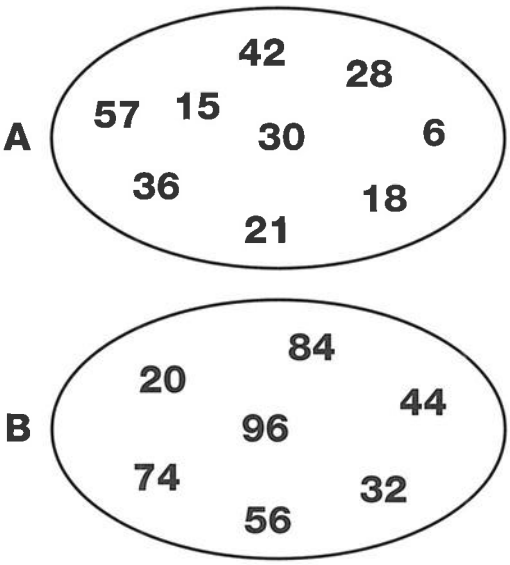

Welk getal hoort niet in ovaal A en welk niet in ovaal B

15 PUZZEL

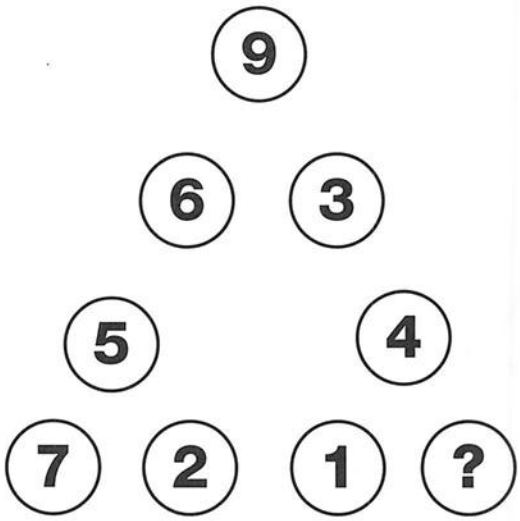

Welk cijfer komt op plaats van het vraagteken?

16 PUZZEL

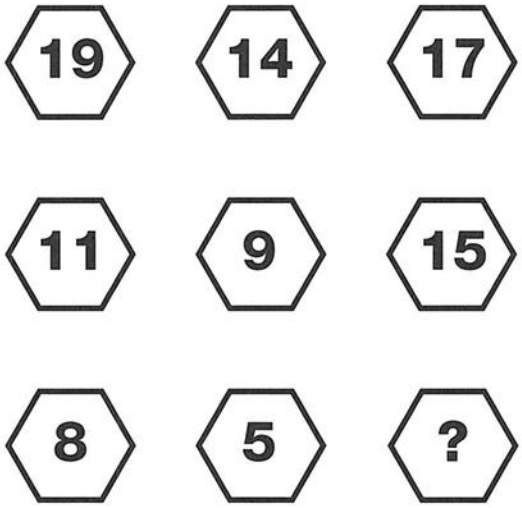

Welk cijfer maakt deze reeks compleet?

17 PUZZEL

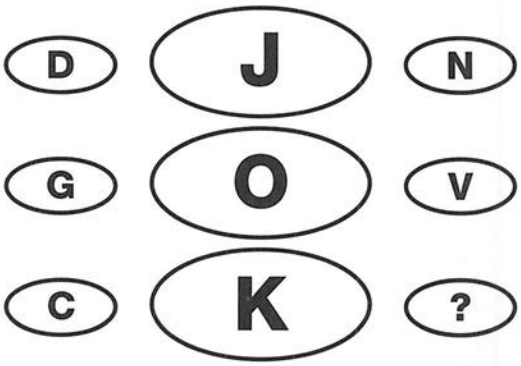

Wat moet er logischerwijs op de plaats van het vraagteken komen?

18 PUZZEL

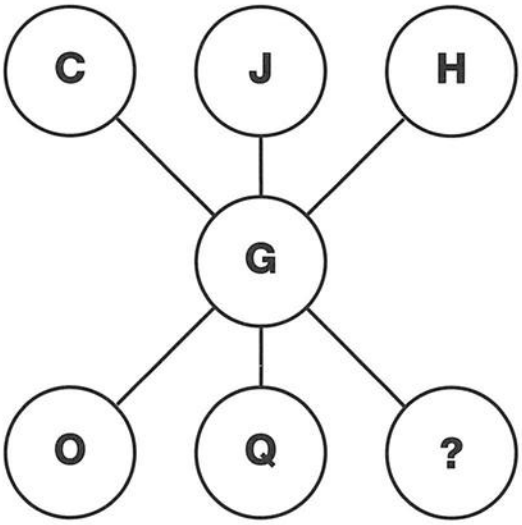

Welke letter maakt de puzzel compleet?

19 PUZZEL

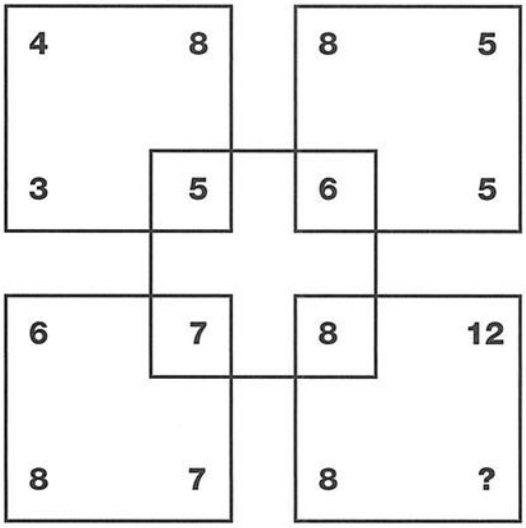

Welk cijfer maakt de puzzel compleet?

20 PUZZEL

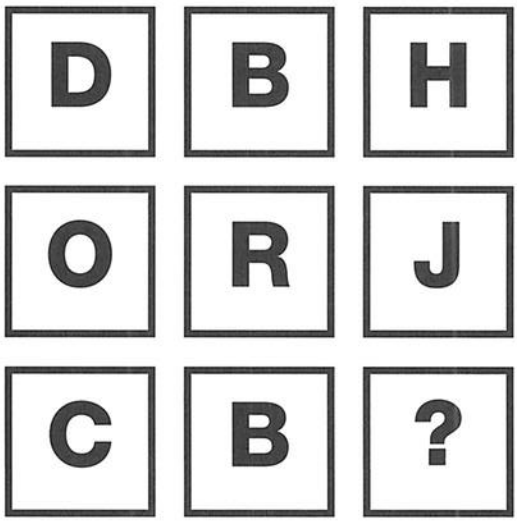

Welke letter moet op de plaats van het vraagteken komen

21 PUZZEL

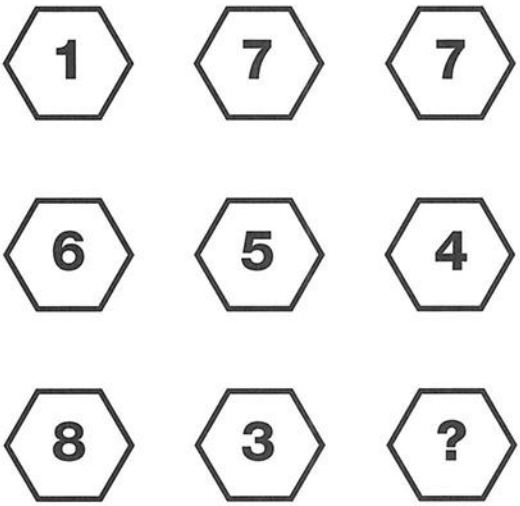

Welk cijfer ontbreekt?

22 PUZZEL

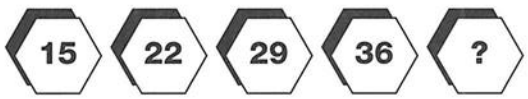

Welk getal ontbreekt?

NIVEAU 5

23 PUZZEL

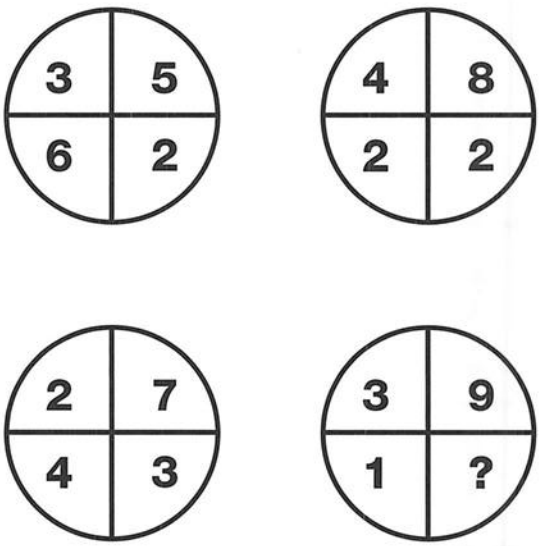

Welk cijfer ontbreekt?

24 PUZZEL

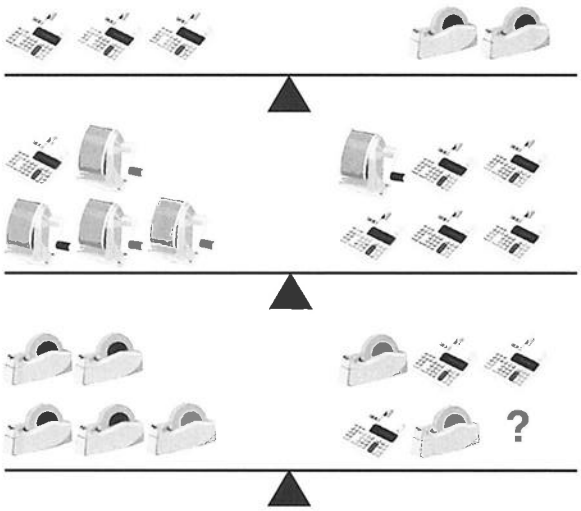

Wat moet op de plaats van het vraagteken komen om het evenwicht te herstellen?

25 PUZZEL

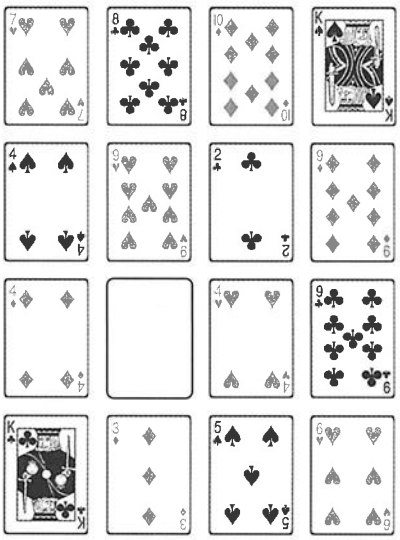

Welke kaart moet op de lege plaats komen?

26 PUZZEL

Welke drie getallen ontbreken hier?

4	6	8	10	12
7	10	13	16	19
10	14	18	22	26
13	18	23	28	33
16	22	?	34	40
19	26	33	?	47
22	30	38	46	?

27 PUZZEL

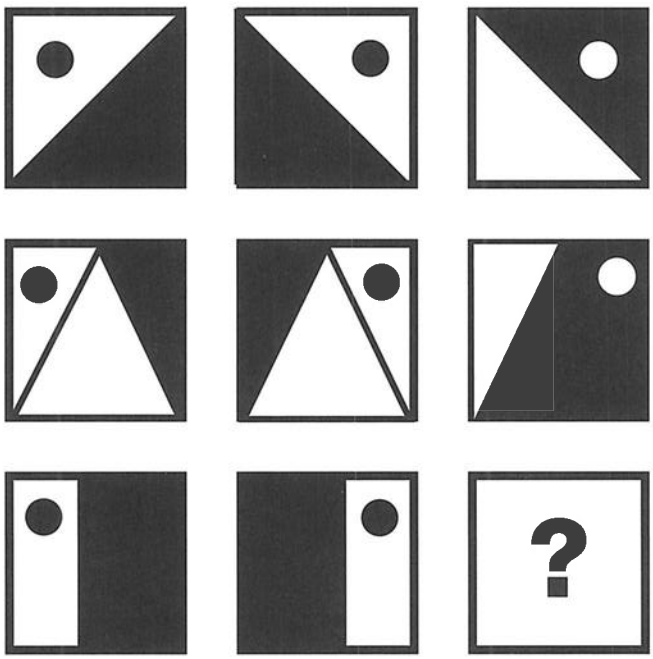

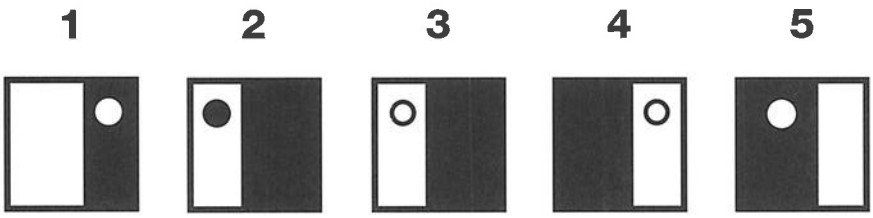

Welk patroon moet op de plaats van het vraagteken komen?

28 PUZZEL

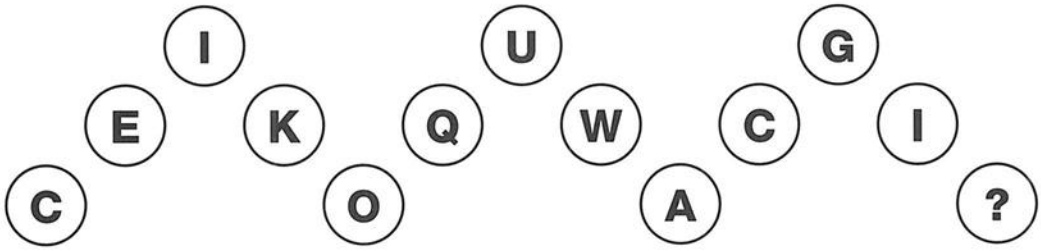

Welke letter moet logischerwijs op de plaats van het vraagteken komen?

1 PUZZEL

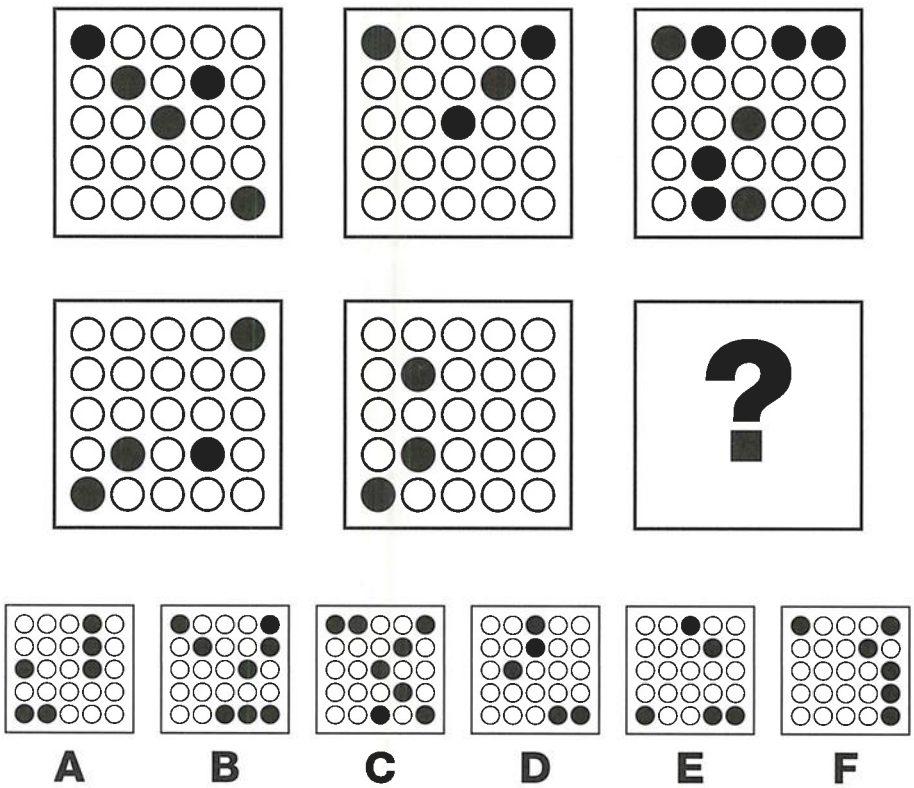

Welk van de onderstaande zes patronen moet op de plaats van het vraagteken komen?

2 PUZZEL

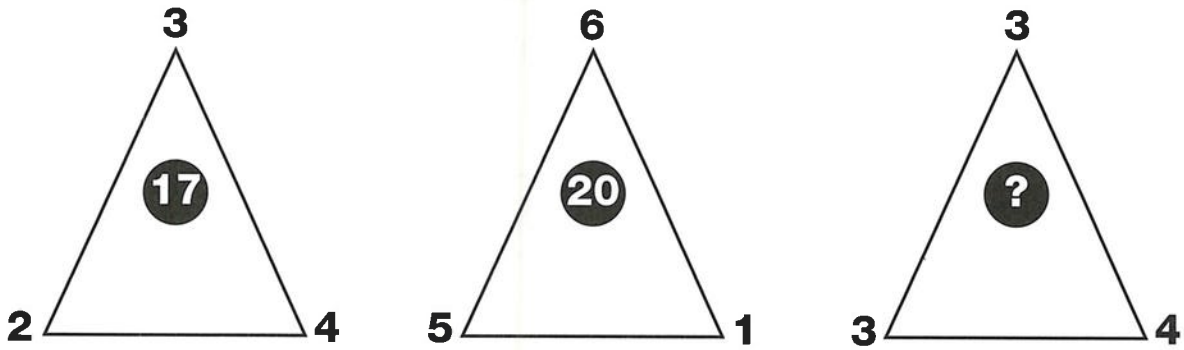

Welk getal ontbreekt in de laatste driehoek?

3 PUZZEL

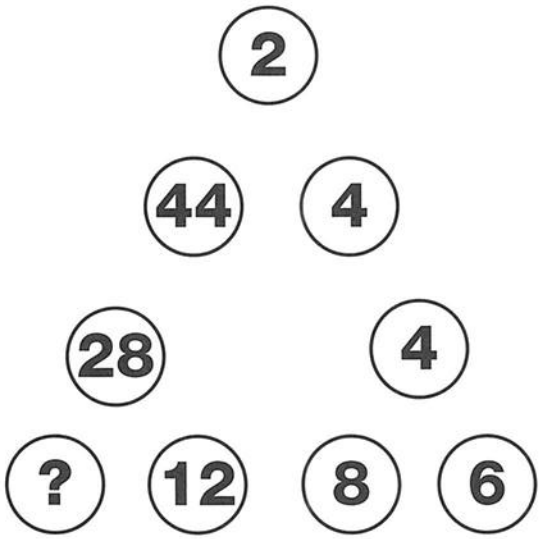

Welk getal ontbreekt?

4 PUZZEL

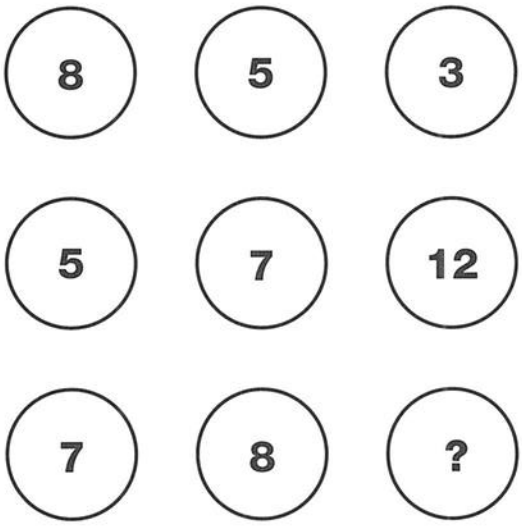

Welk cijfer maakt deze getallenreeks compleet?

5 PUZZEL

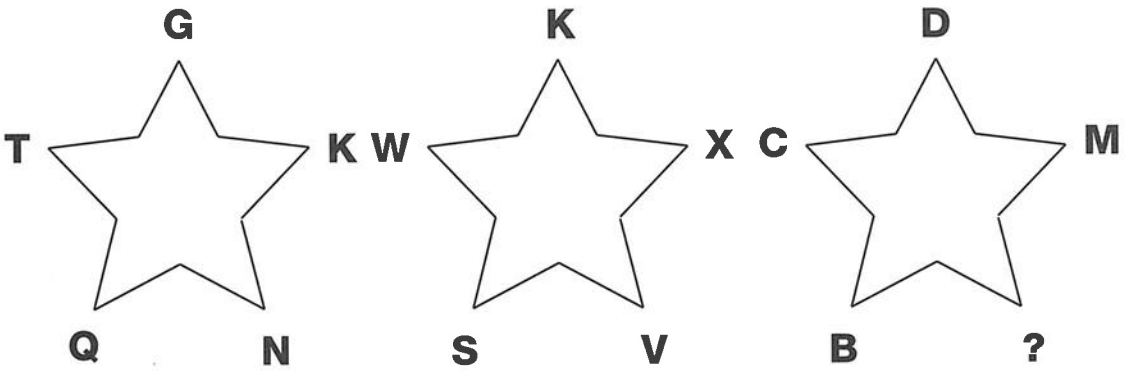

Welke letter maakt de puzzel compleet?

NIVEAU 6

6 PUZZEL

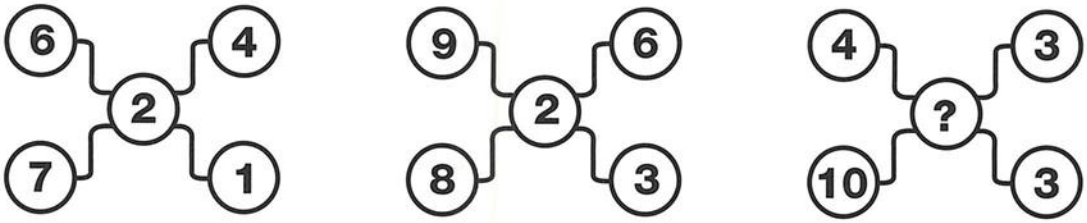

Welk cijfer moet op de plaats van het vraagteken worden ingevuld?

7 PUZZEL

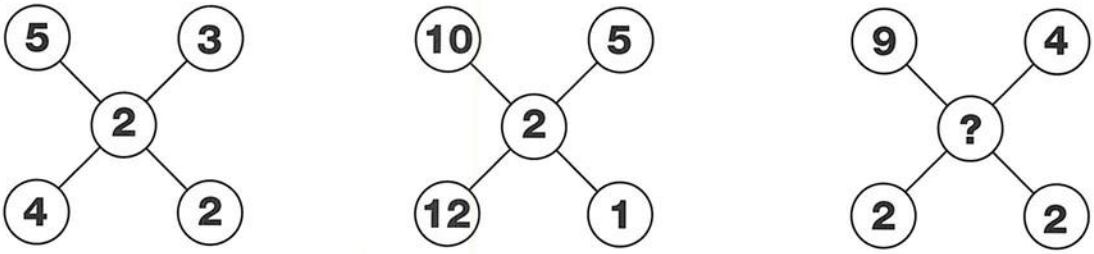

Welk cijfer ontbreekt in de laatste figuur?

8 PUZZEL

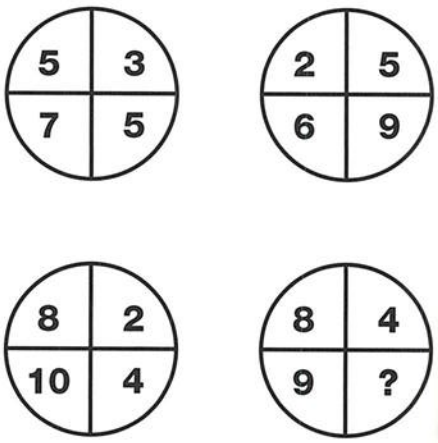

Welk cijfer moet op de plaats van de cirkel rechtsonder worden ingevuld?

9 PUZZEL

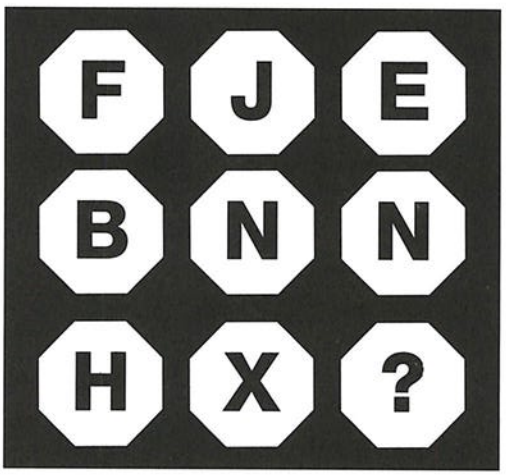

Welke letter maakt de puzzel compleet?

10 PUZZEL

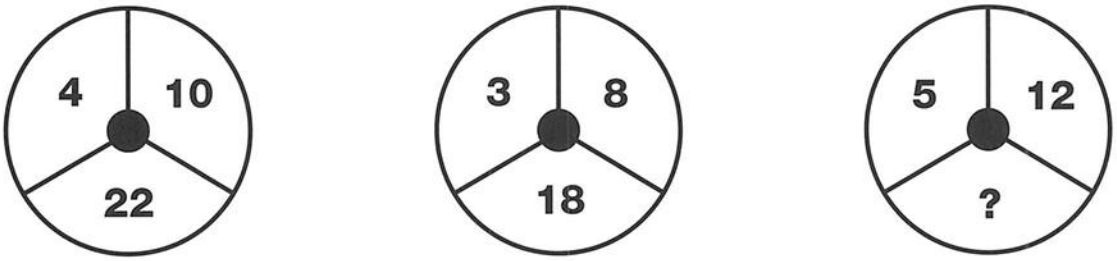

Welk getal ontbreekt in de laatste cirkel?

11 PUZZEL

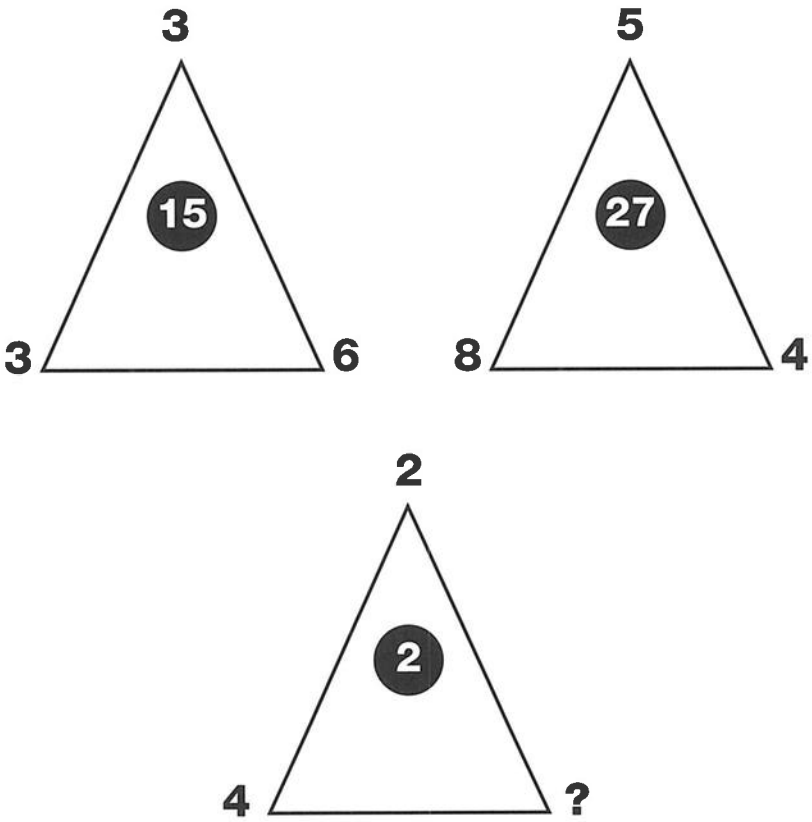

Welk cijfer ontbreekt bij de onderste piramide?

12 PUZZEL

Welk cijfer moet op de plaats van het vraagteken komen?

3	3	7
1	5	1
1	8	?

13 PUZZEL

Welke letter maakt onderstaande reeks compleet?

J	K
M	P
T	Y
E	L
T	C
M	?

14 PUZZEL

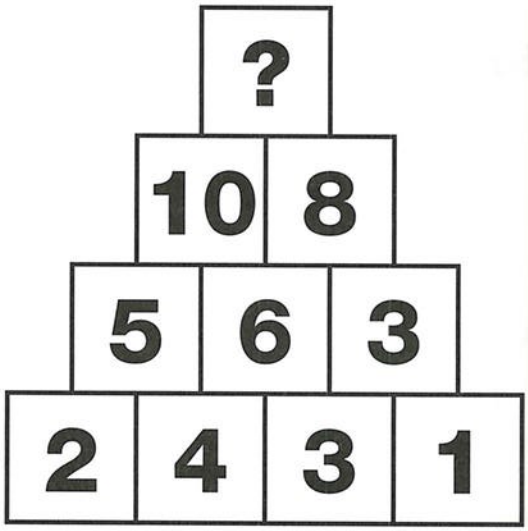

Welk getal moet op de top van deze getallenpiramide worden ingevuld?

15 PUZZEL

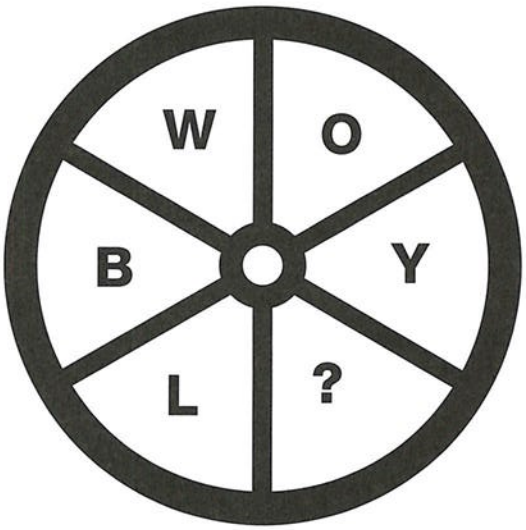

Welke letter maakt de puzzel compleet?

16 PUZZEL

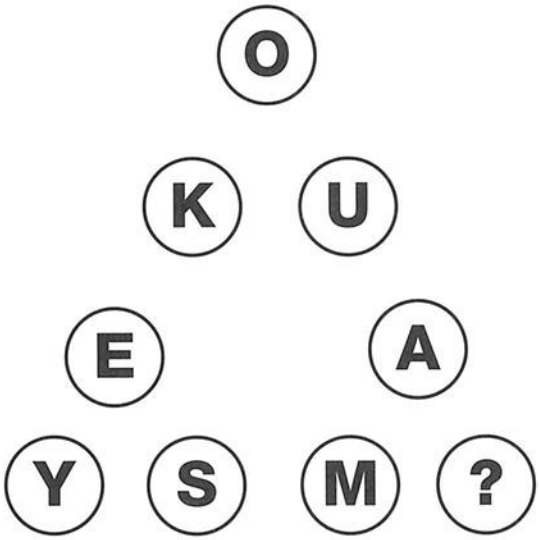

Welke letter ontbreekt in deze driehoek?

17 PUZZEL

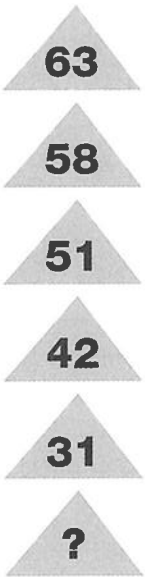

Welk getal maakt deze reeks compleet?

18 PUZZEL

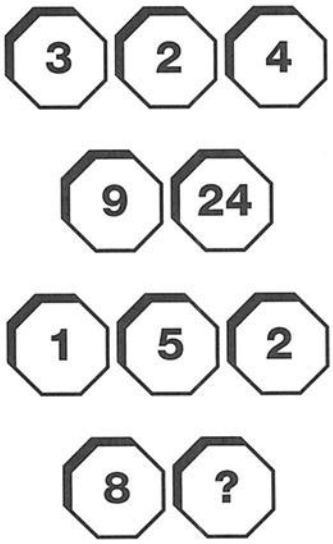

Wat moet er logischerwijs op de plaats van het vraagteken komen?

19 PUZZEL

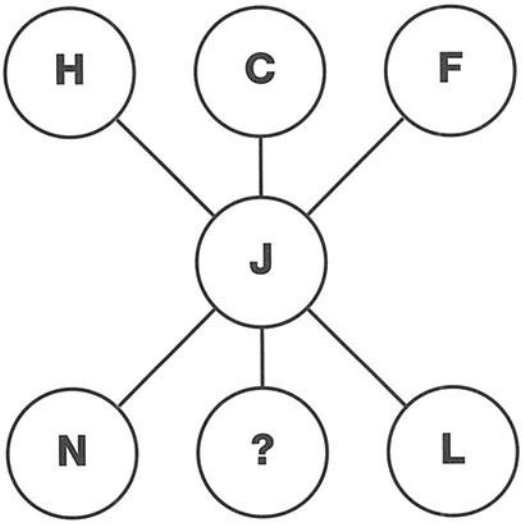

Welke letter ontbreekt?

20 PUZZEL

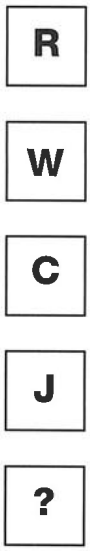

Welke letter maakt deze reeks compleet?

21 PUZZEL

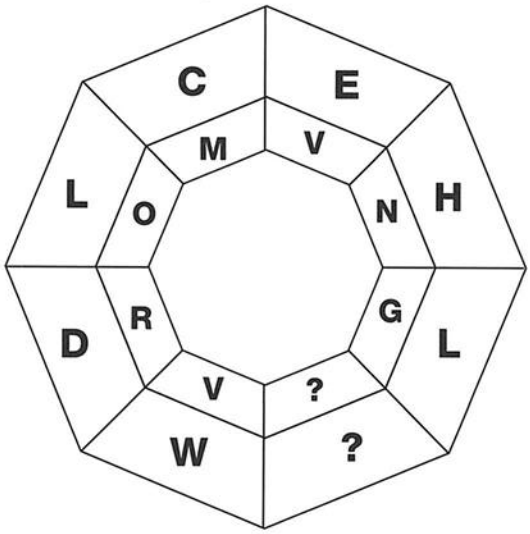

Welke letters moeten hier op de plaats van de vraagtekens komen?

22 PUZZEL

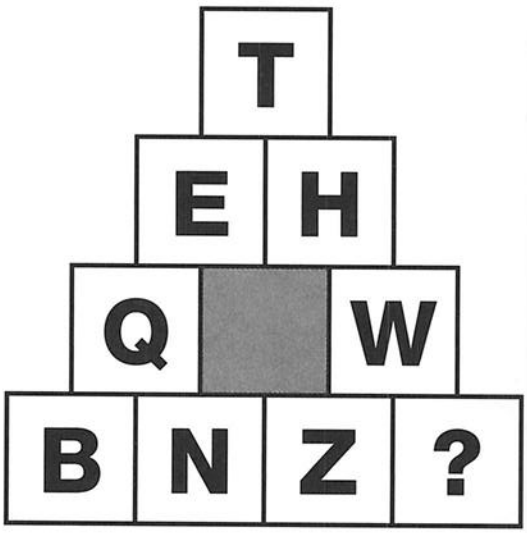

Welke letter maakt de piramide compleet?

23 PUZZEL

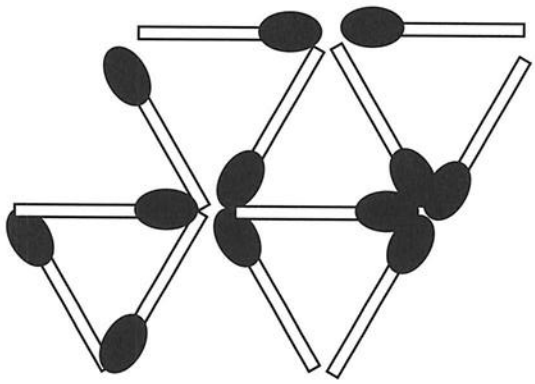

Kunt u door het verplaatsen van vier lucifers drie gelijkzijdige driehoeken maken?